1ねんせい

# さくらんぼけいさん ひきざん ステップ２（２）

ねん　　くみ　なまえ

(1) 12-3=

10

(2) 16-7=

10

(3) 11-8=

10

(4) 15-7=

10

(5) 13-5=

10

(6) 14-7=

10

(7) 17-9=

10

(8) 12-4=

10

(9) 15-8=

10

(10) 11-6=

10

(11) 13-9=

10

(12) 12-8=

10

(13) 14-5=

10

(14) 13-4=

10

(15) 14-5=

10

(16) 11-7=

10

幼児・小学生・中学生向けの無料学習プリントサイト 学習プリント.com

このプリントはウェブサイトで無料ダウンロードできます　http:// 学習プリント .com